One More and One Less

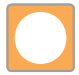

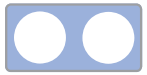

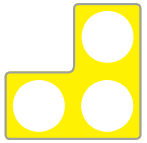

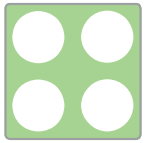

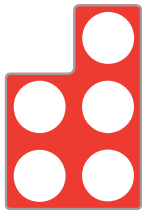

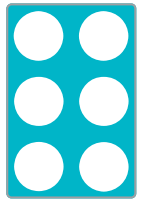

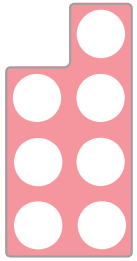

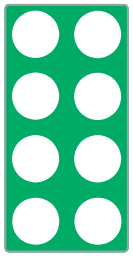

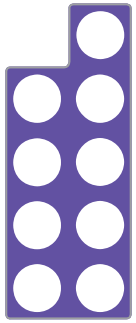

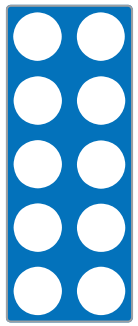

Can you write one more and one less than the Numicon Shapes?

visit twinkl.com
visit oxfordprimary.co.uk/numicon-apparatus

Numicon is a registered trade mark © Oxford University Press.

One More and One Less **Answers**

Can you write one more and one less than the Numicon Shapes?

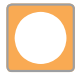

0	2

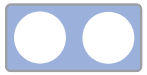

1	3

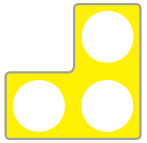

2	4

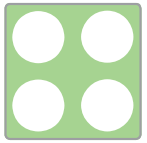

3	5

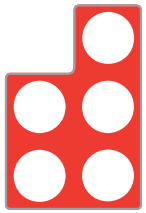

4	6

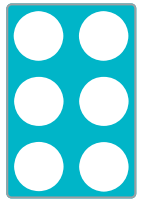

5	7

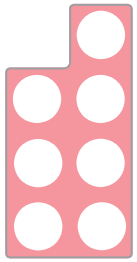

6	8

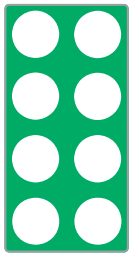

7	9

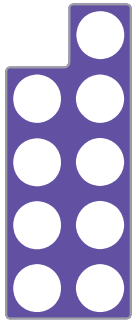

8	10

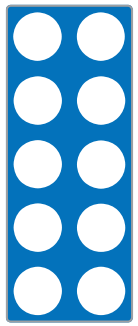

9	11

visit twinkl.com
visit oxfordprimary.co.uk/numicon-apparatus

Numicon is a registered trade mark © Oxford University Press.